# The Very Hungry Caterpillar

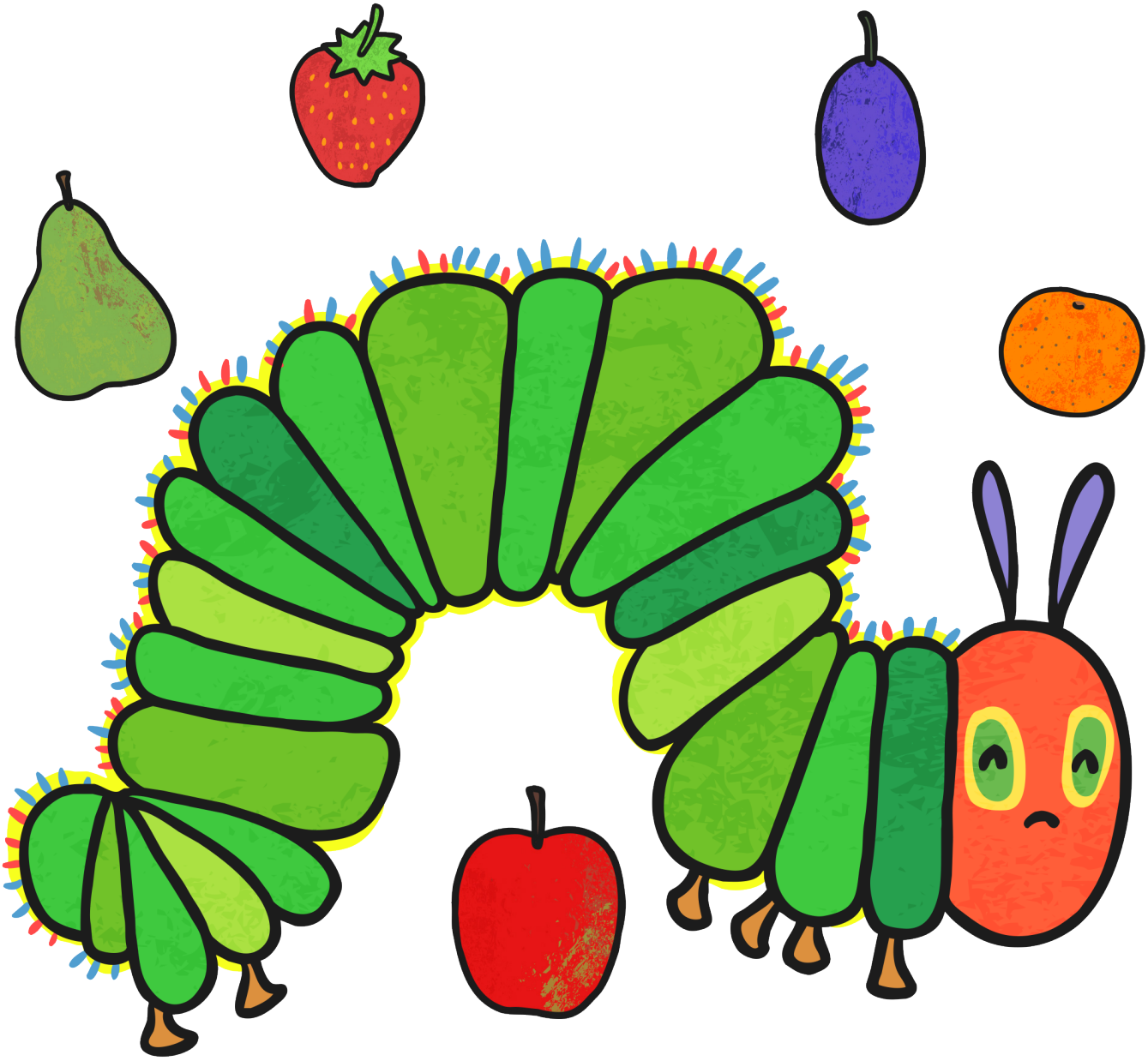

Name: _____

# The Very Hungry Caterpillar Numbers and Counting Sheet

Can you draw a line from the number to the correct amount of fruit?

1

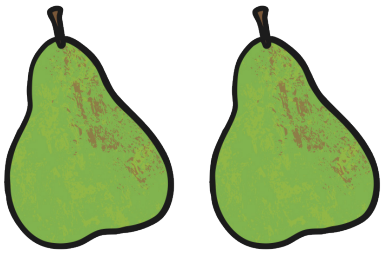

2

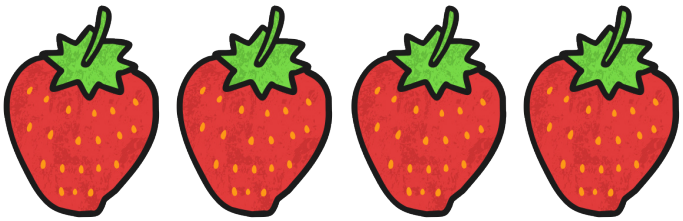

3

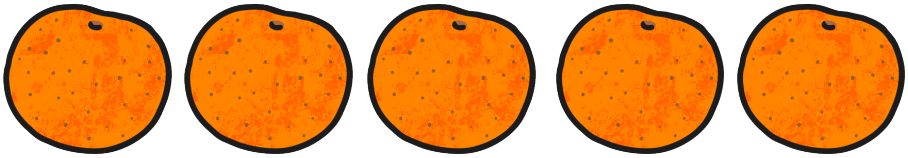

4

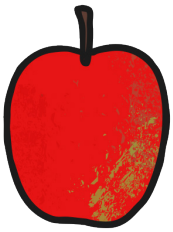

5

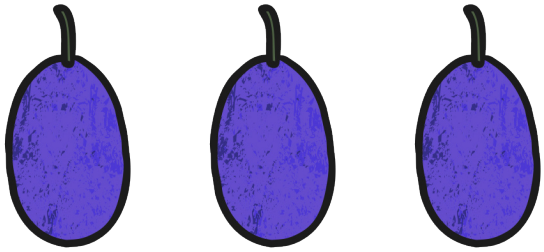



visit twinkl.com

# The Very Hungry Caterpillar Counting Sheet

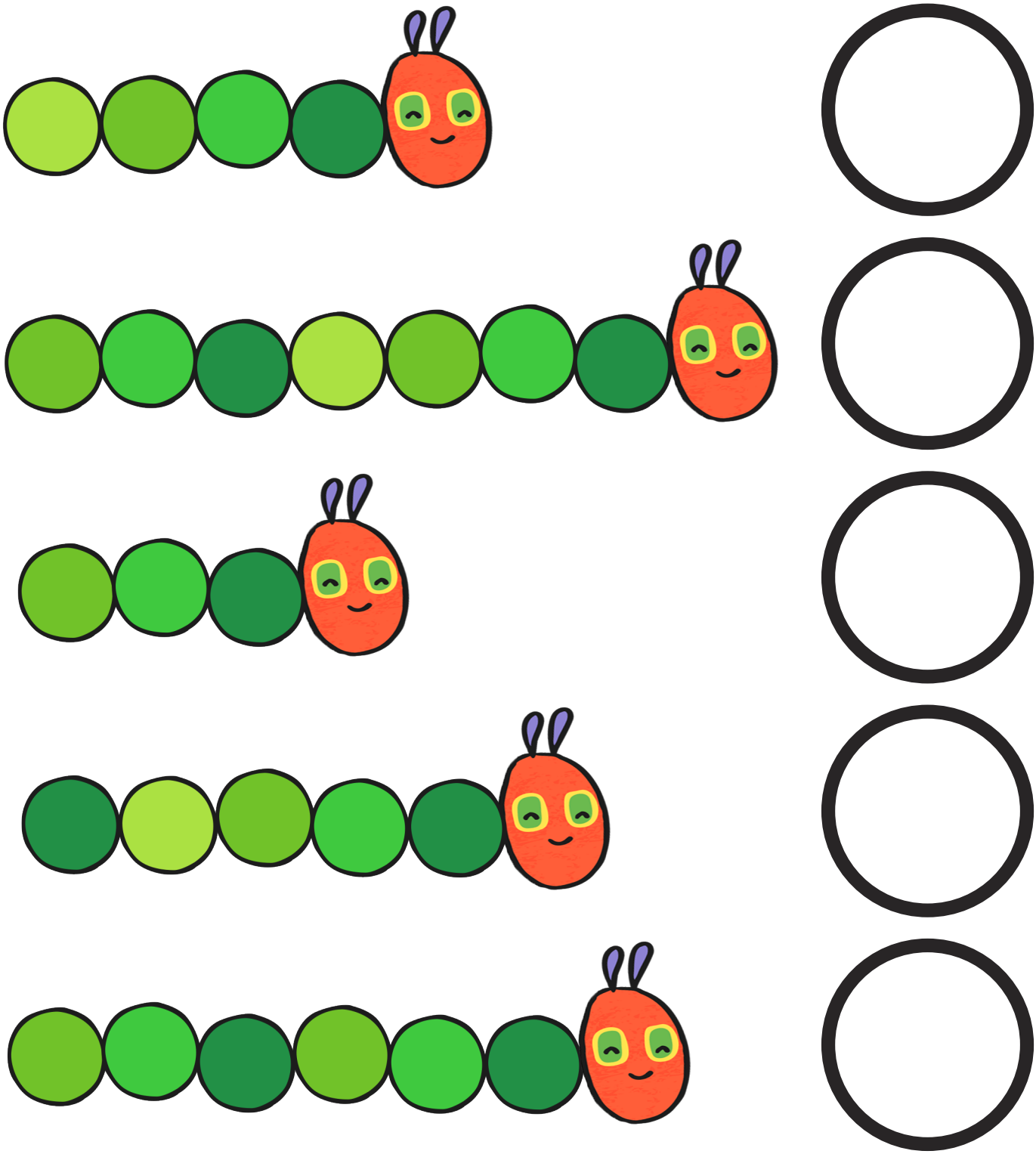

Can you count how many pieces the caterpillar has on its body?

visit twinkl.com

# The Very Hungry Caterpillar Counting and Tracing Sheet

Trace the bodies for the caterpillars.
How many pieces can you count?

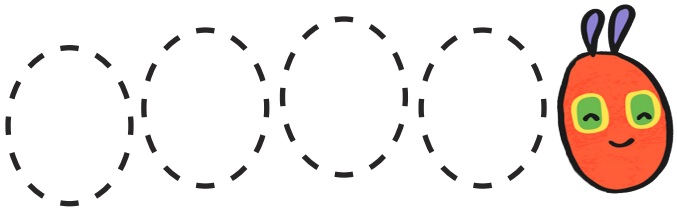

4

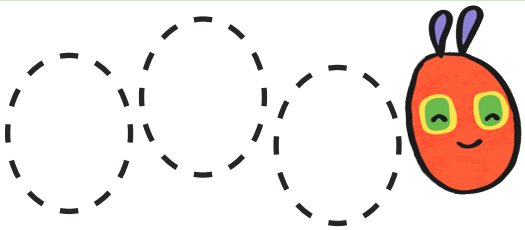

_____

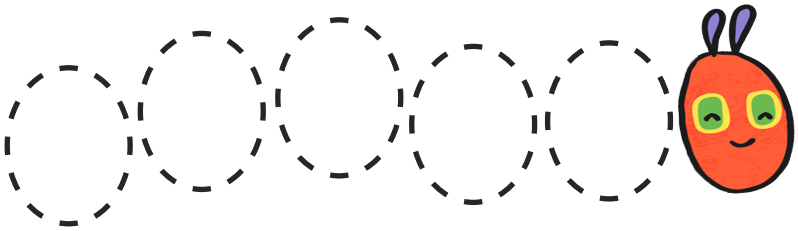

_____

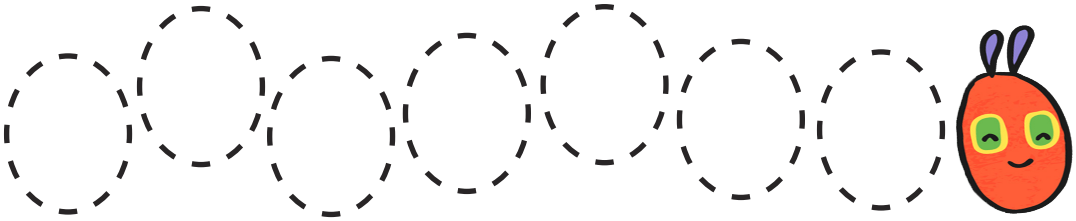

_____

Now draw your own caterpillar.

How many pieces did you use? _____



visit twinkl.com

# The Very Hungry Caterpillar Addition Sheet

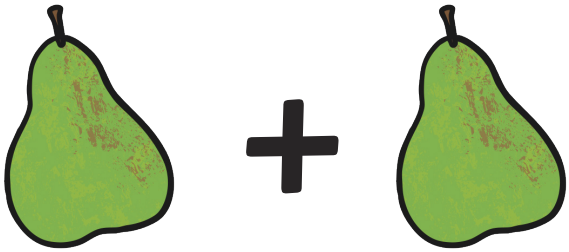

Write the answers in the circles.

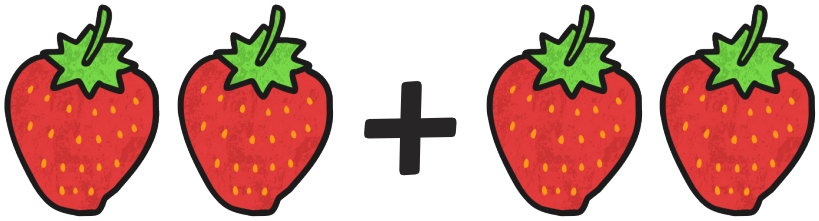

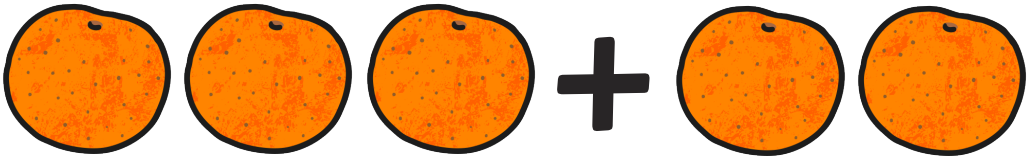

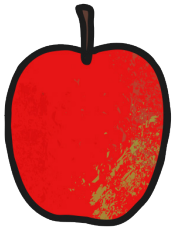

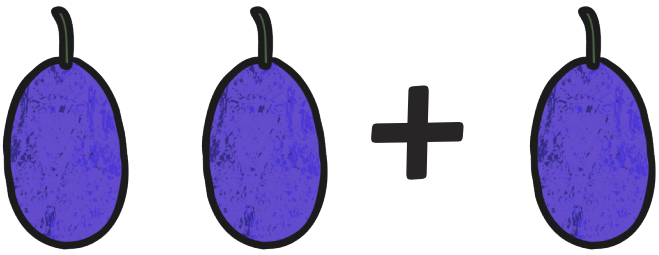



visit twinkl.com

# The Very Hungry Caterpillar Pattern Sheet

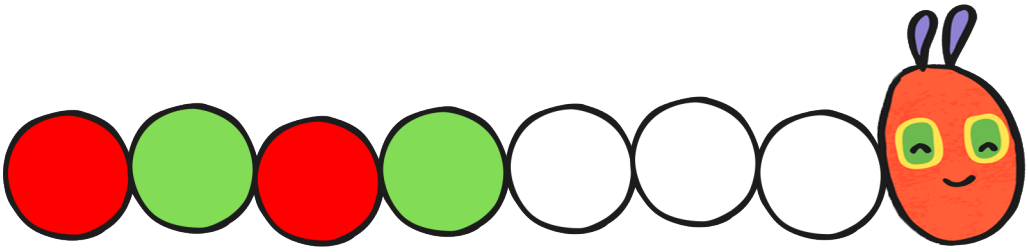

Continue the patterns below.

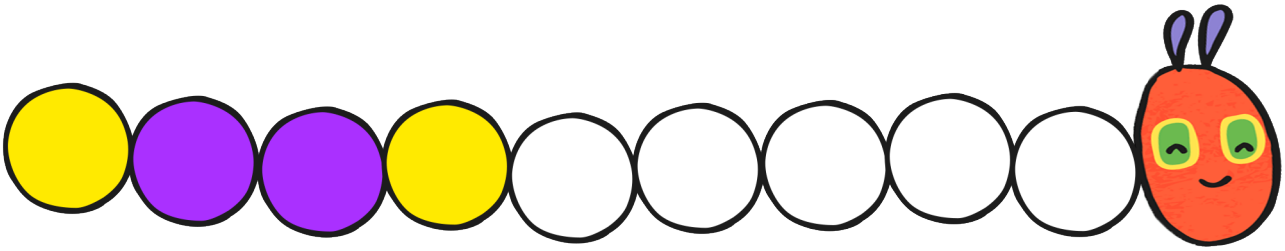

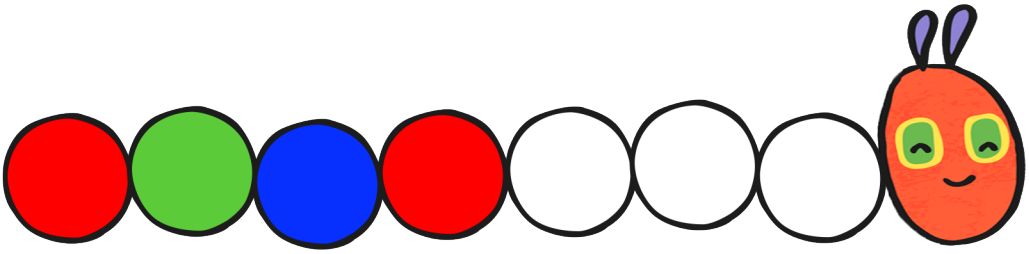

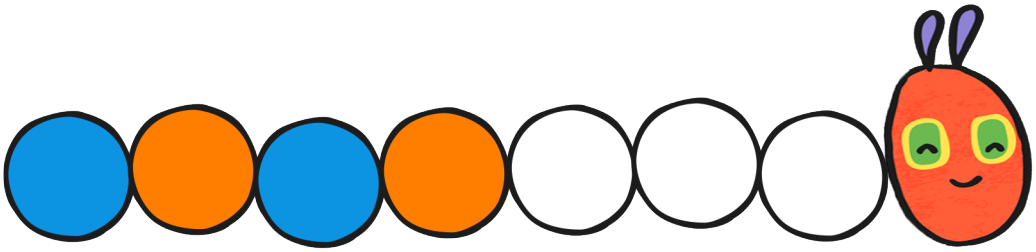

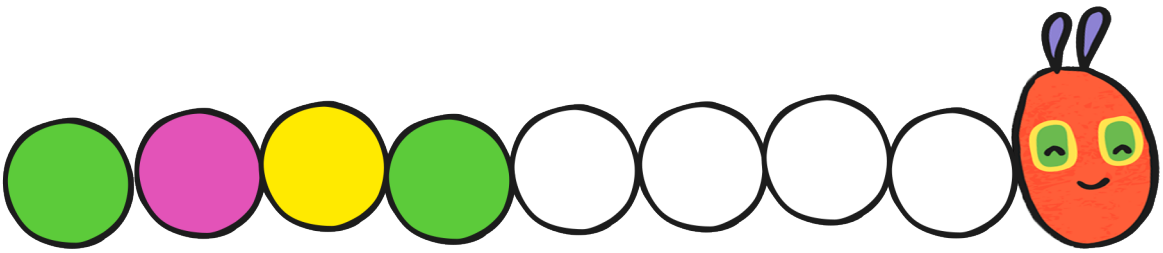



visit twinkl.com