Reception Home learning

Please complete this pack throughout the week

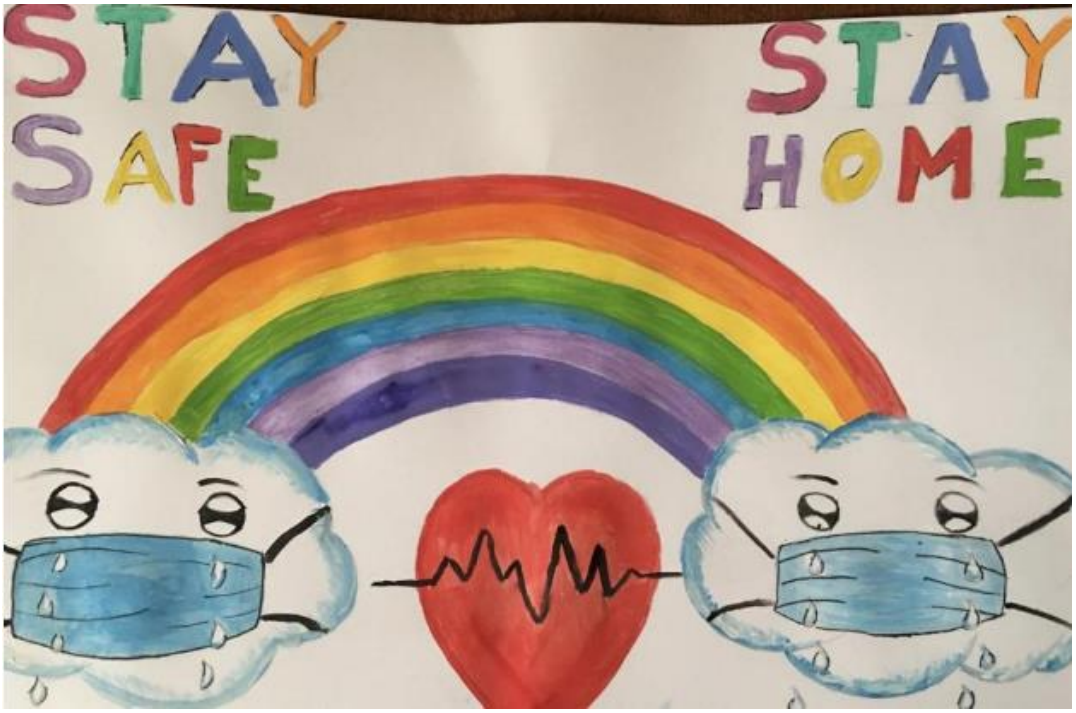

Week Beginning 27/04/2020

Discuss with the adults at home about 'Symmetry'

What is symmetry? What items in your house are symmetrical?

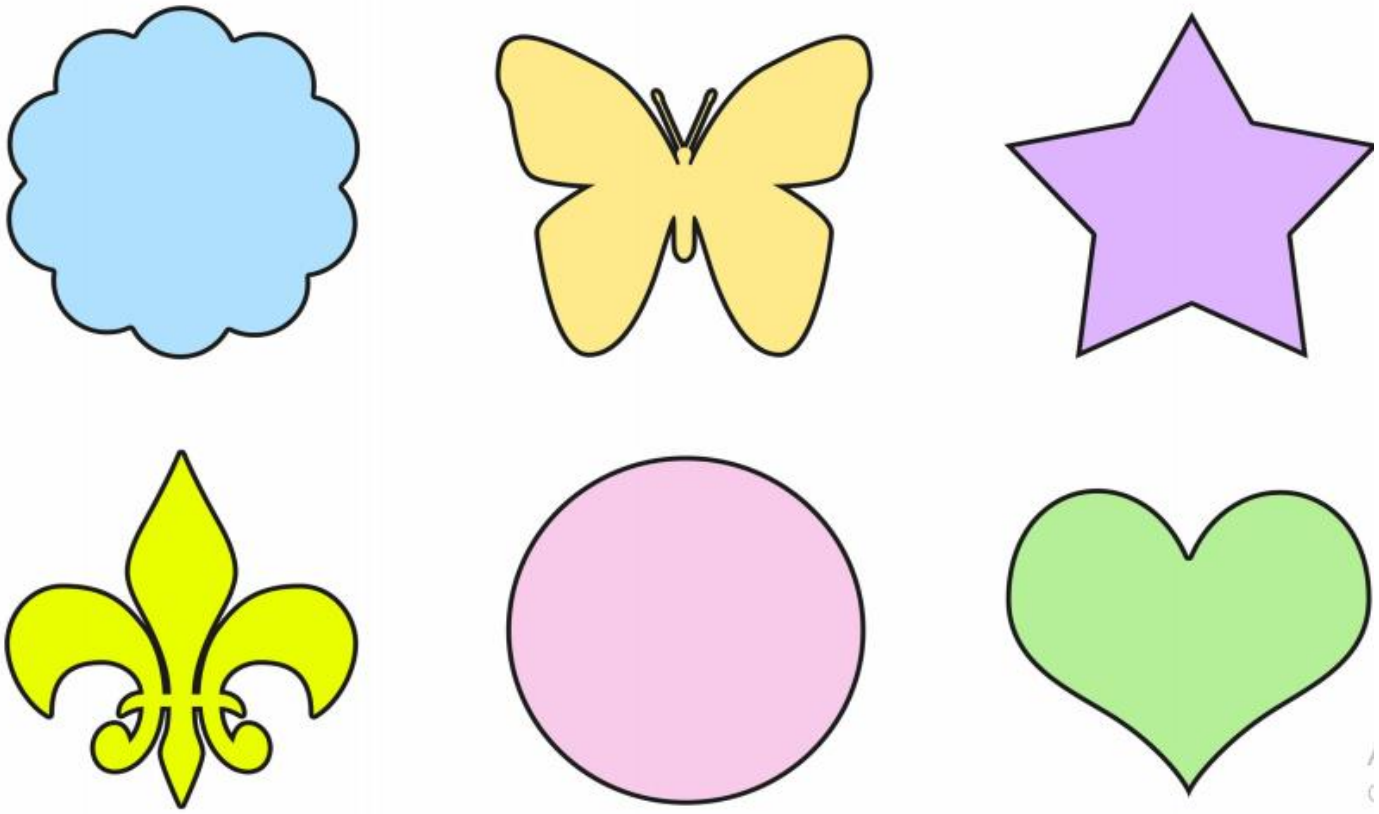

Are these shapes symmetrical?

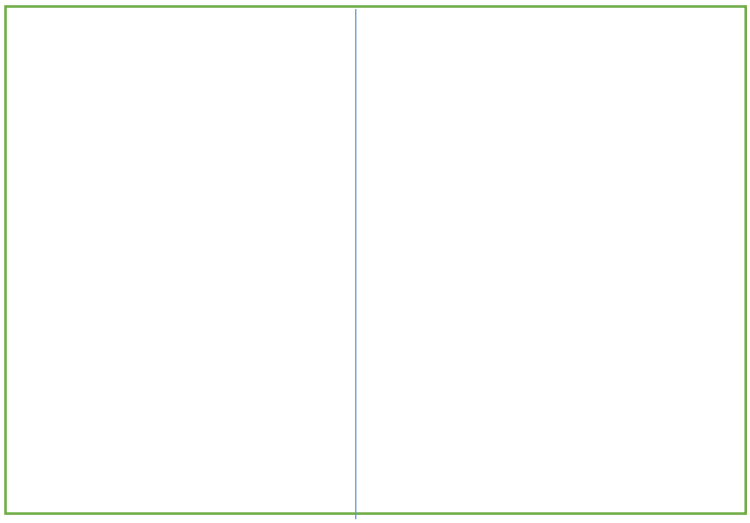

Can you create a symmetrical shape?

Symmetrical Butterflies

Complete the butterfly below.

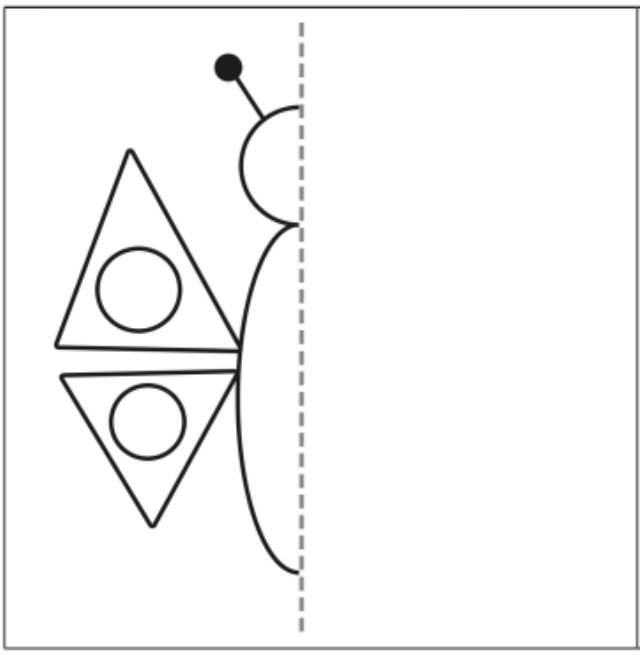

Complete the butterfly below.

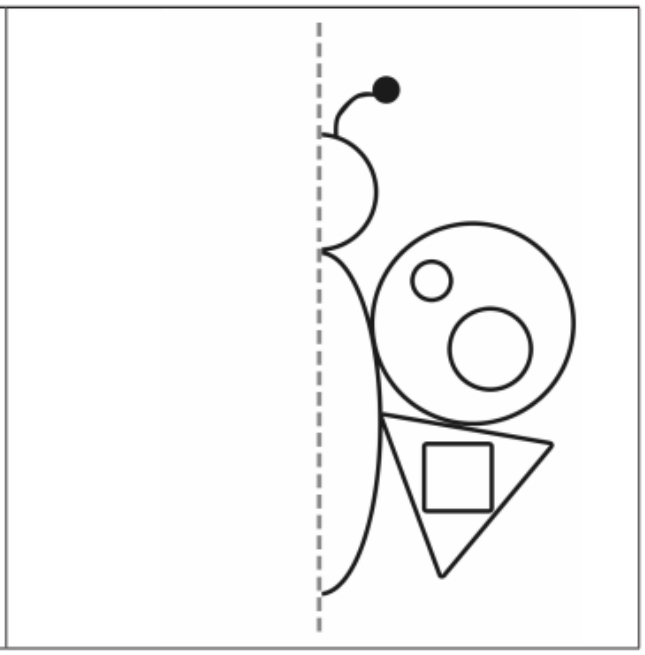

Complete the butterfly below.

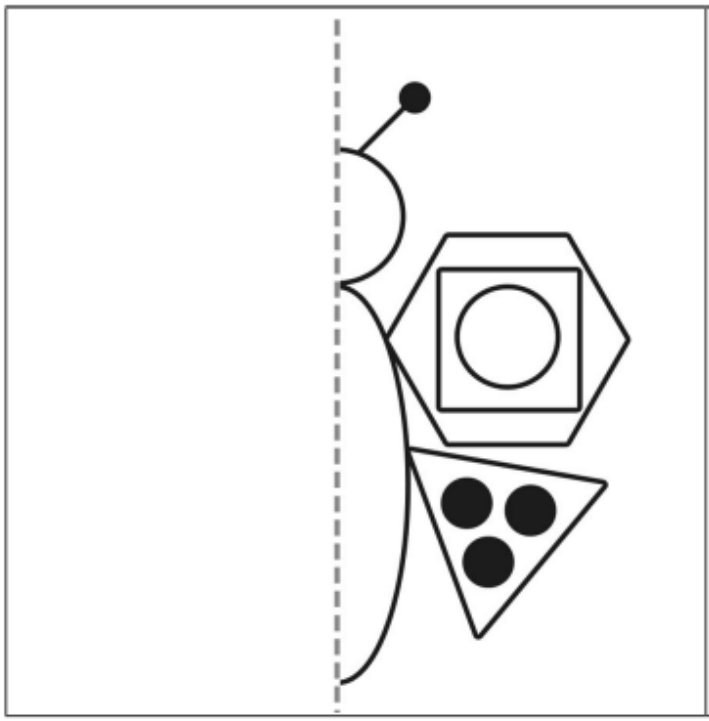

Now draw your own symmetrical butterfly!

There are: _____ triangles _____ circles _____ squares _____ ovals _____ hexagons

Arctic

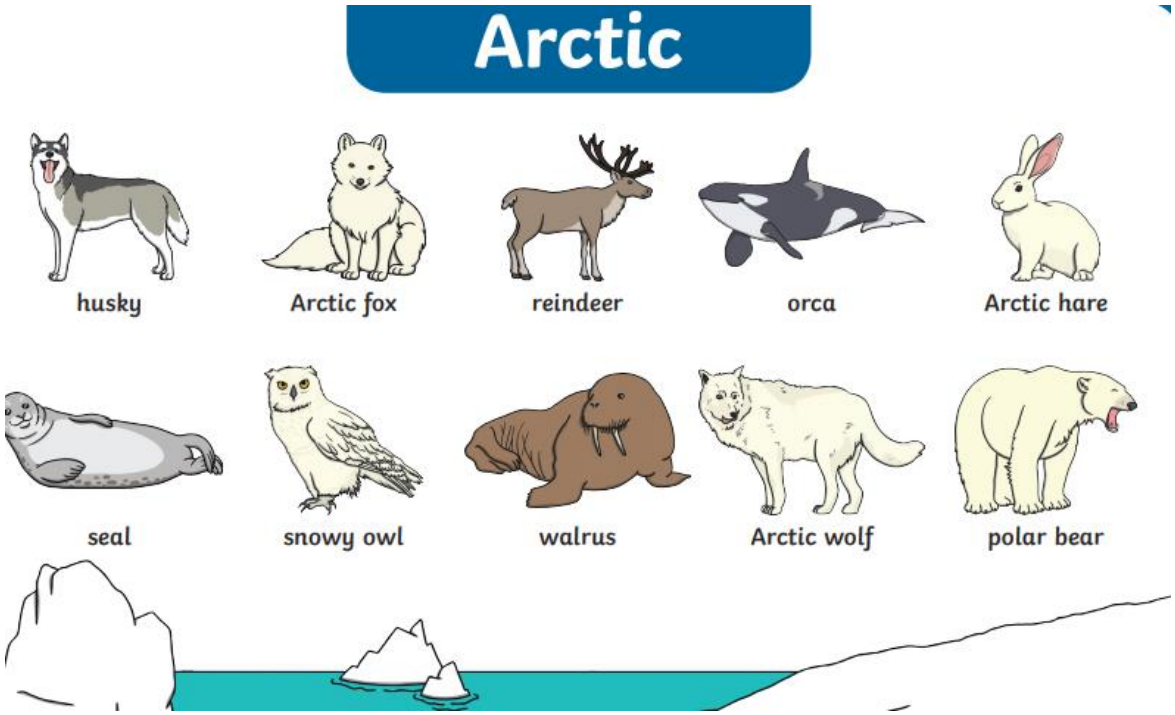

Watch the video then complete the sheet below

https://www.youtube.com/watch?v=_kA-_aro3lI

Key words that can support you with your worksheets.

In the Arctic I see...

1. _____
2. _____
3. _____
4. _____
5. _____
6. _____
7. _____
8. _____
9. _____
10. _____

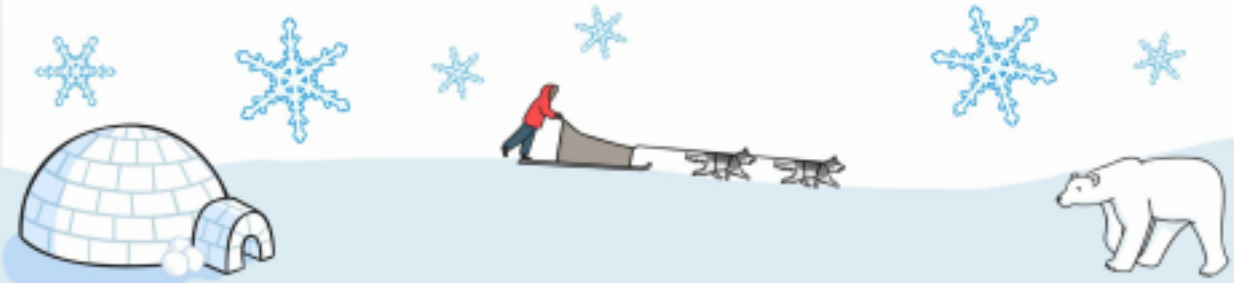

What can you see in the Arctic?

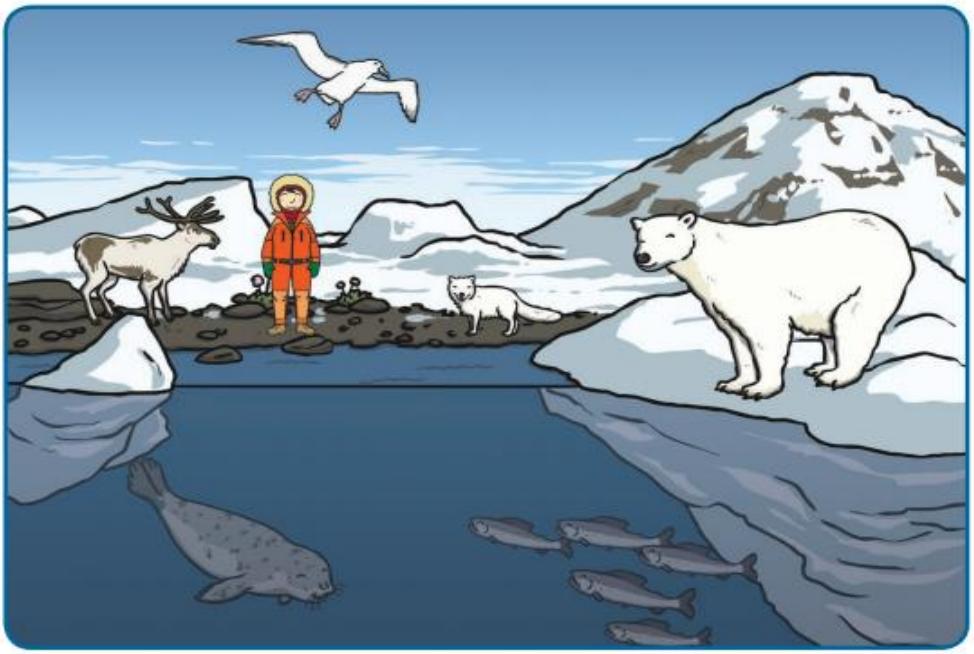

Write some sentences about the picture.

Example: The seal can swim.

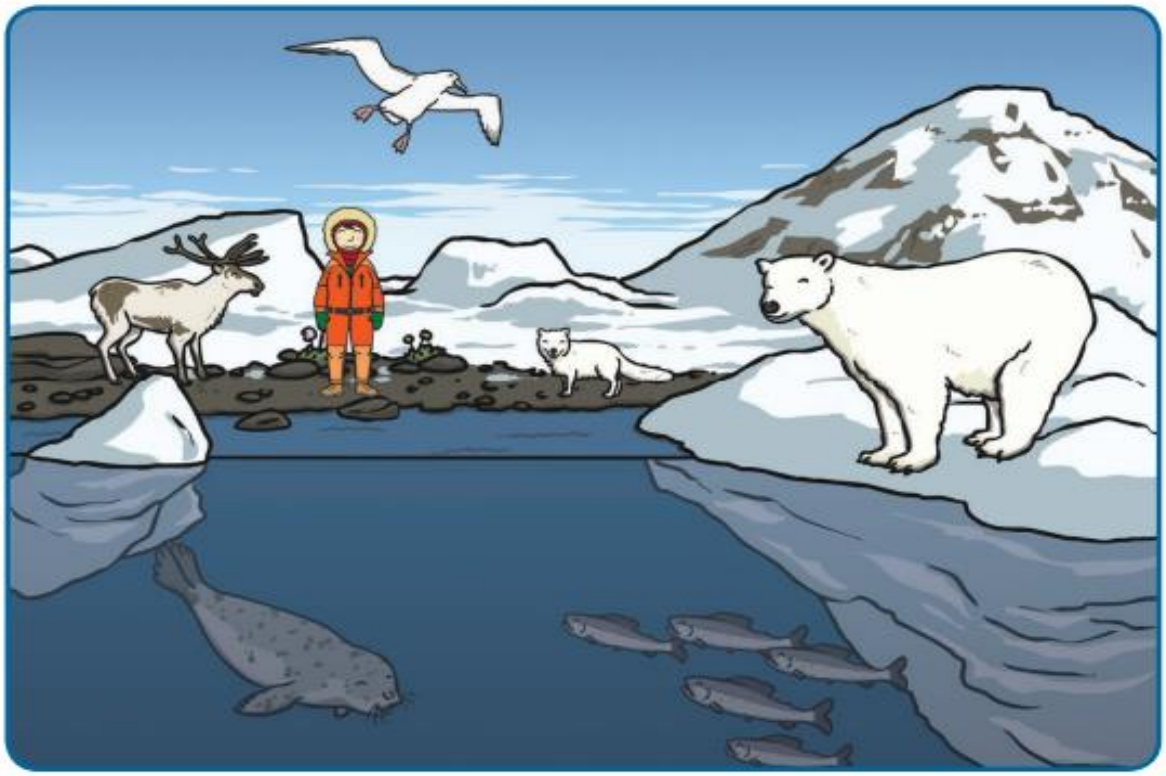

Write some sentences about the picture.

2D Shape Colouring

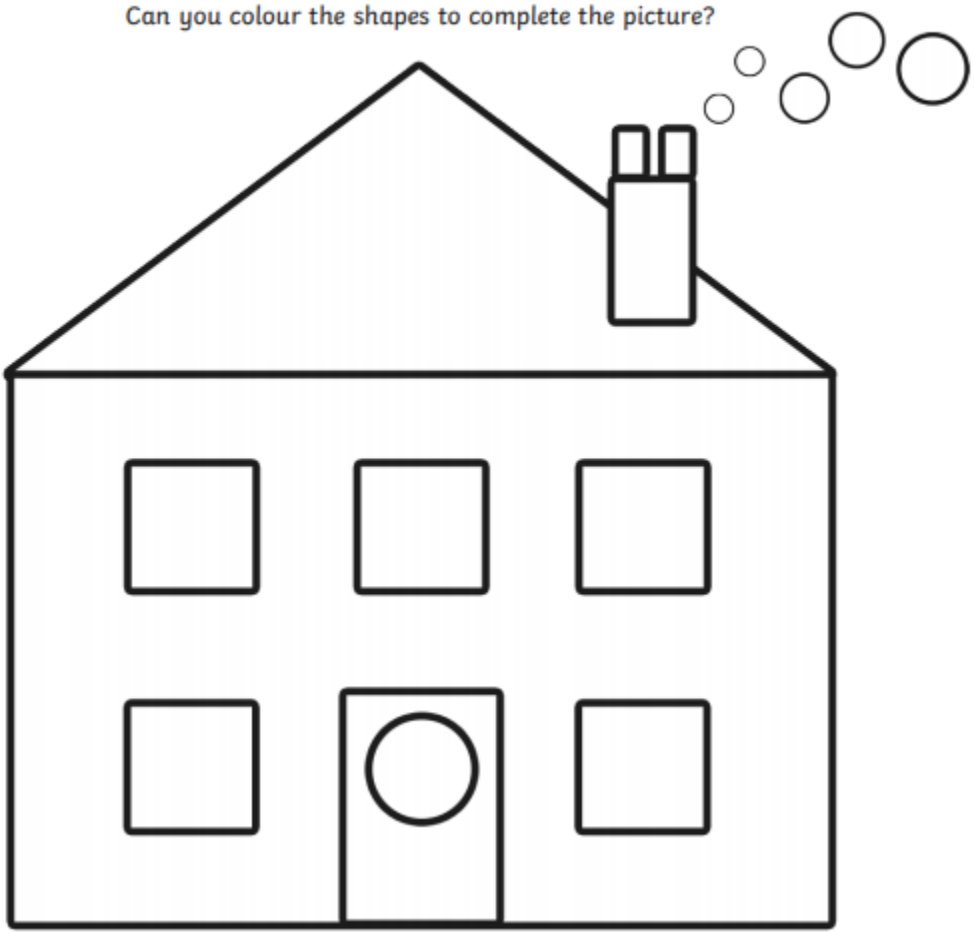

Can you colour the shapes to complete the picture?

Key:

= red

= blue

= yellow

= green

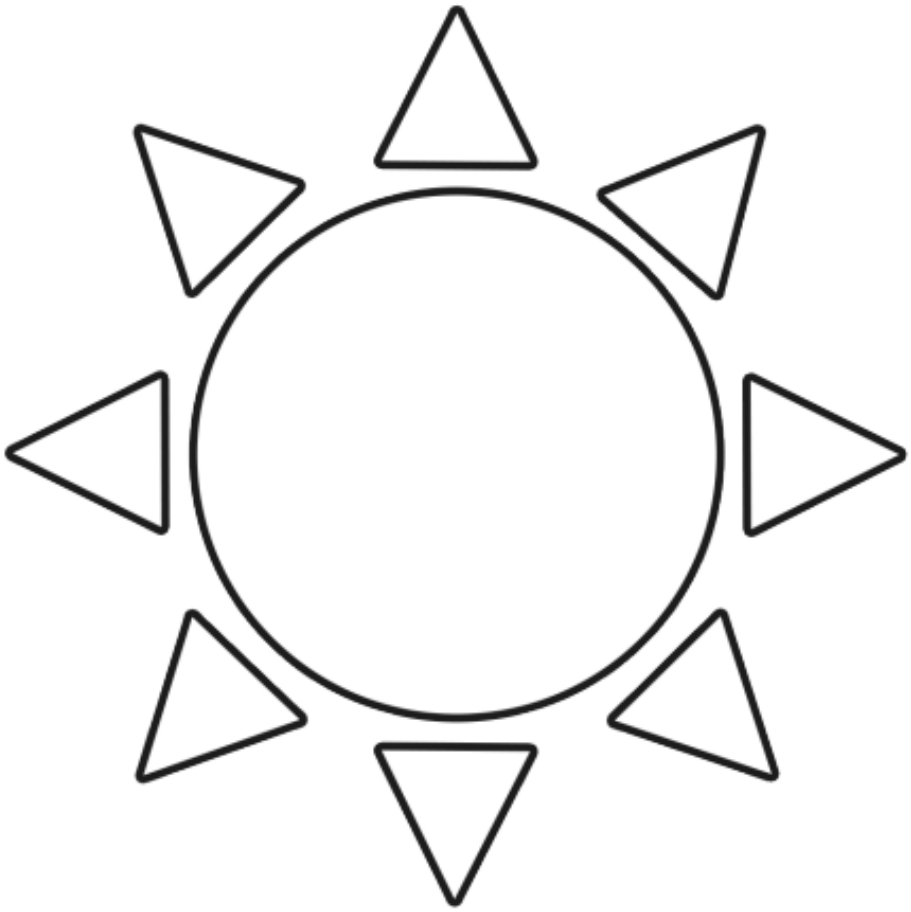

Key:

= yellow

= orange

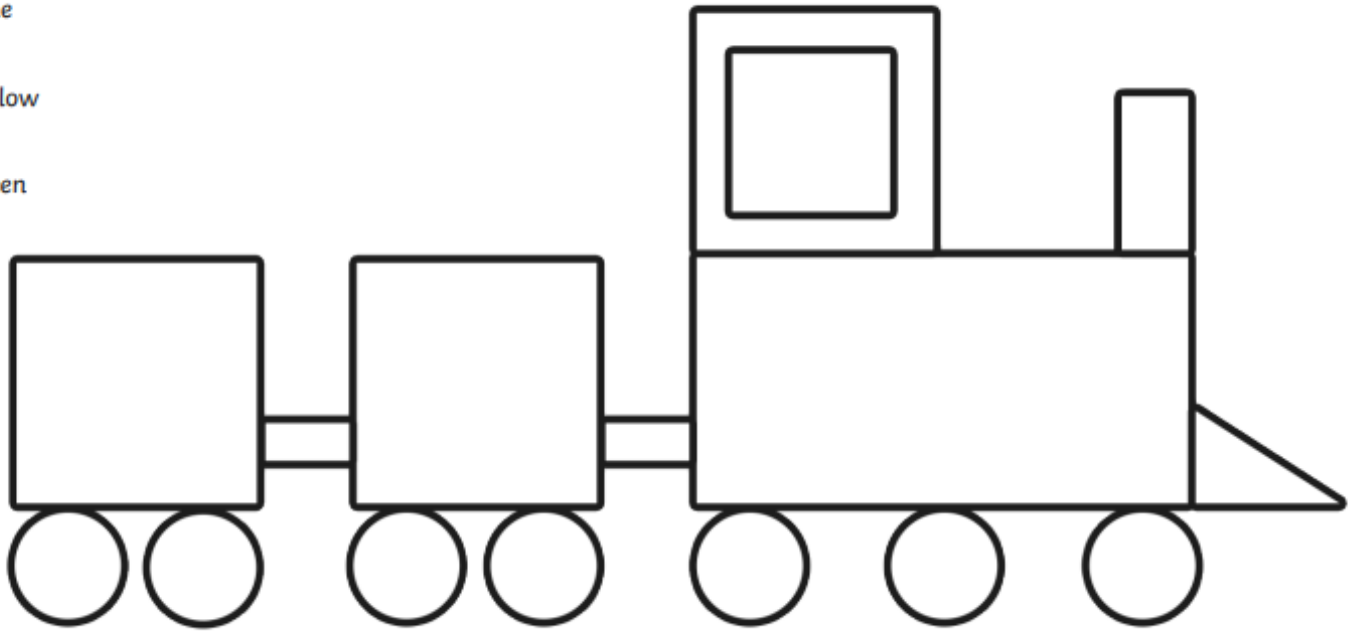

Key:

= brown

= blue

= yellow

= green

Key:

= purple

= yellow

= green

= blue

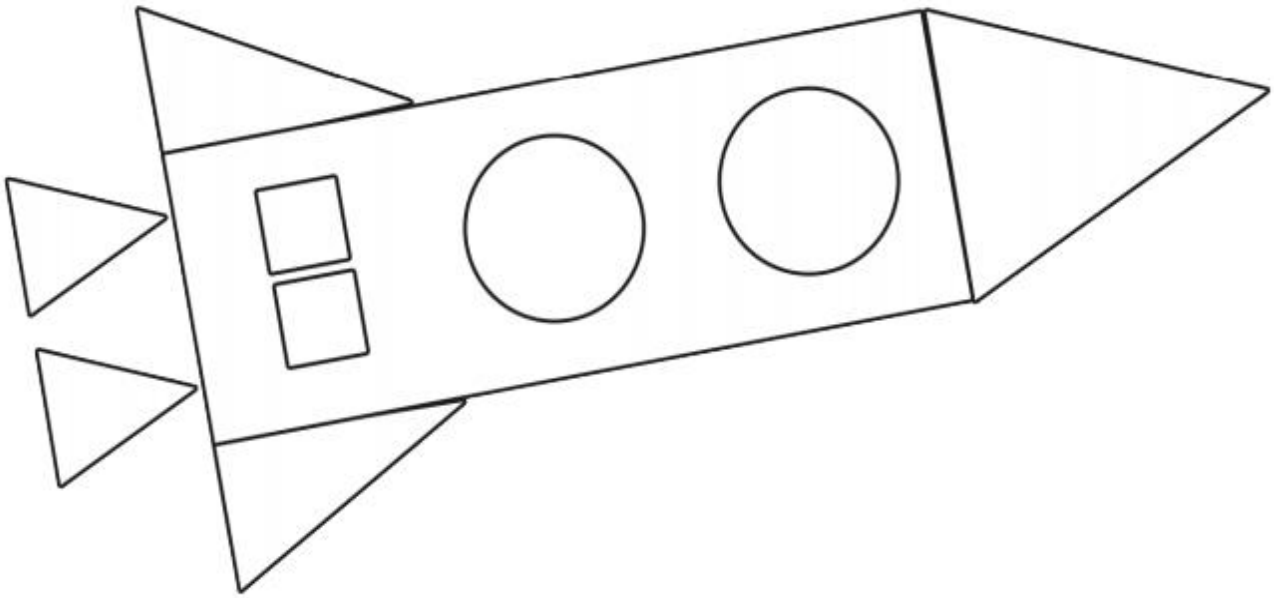

Ladybird Halving to 10

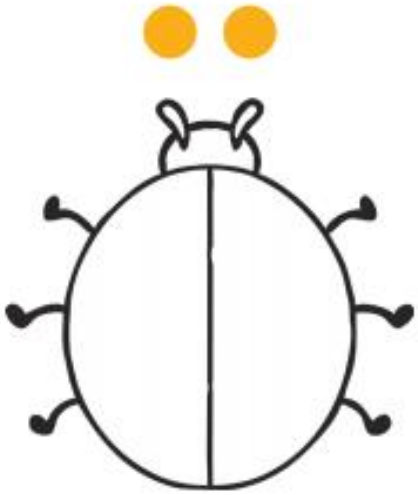

Half of 2 is _____

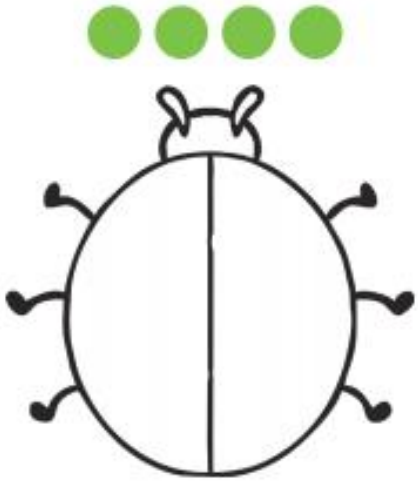

Half of 4 is _____

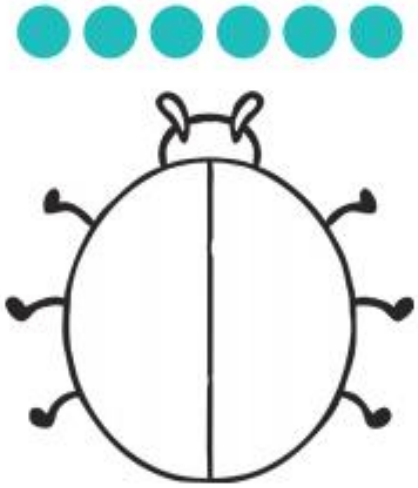

Half of 6 is _____

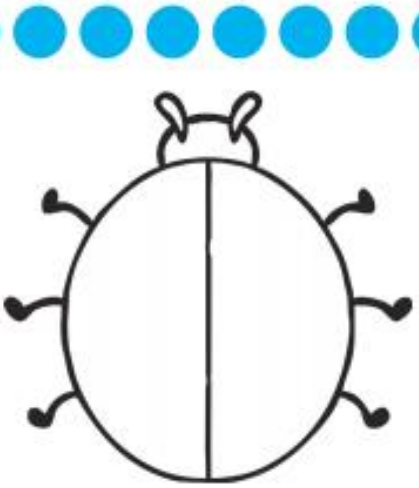

Half of 8 is _____

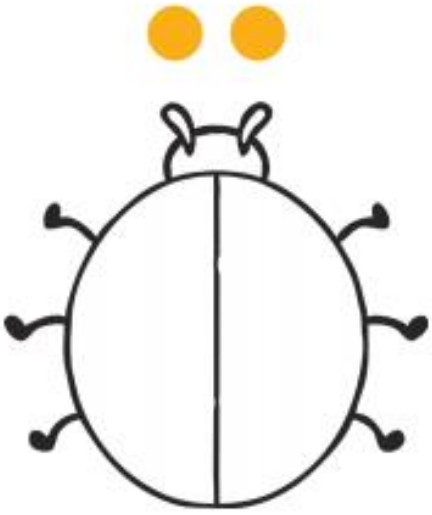

Half is _____

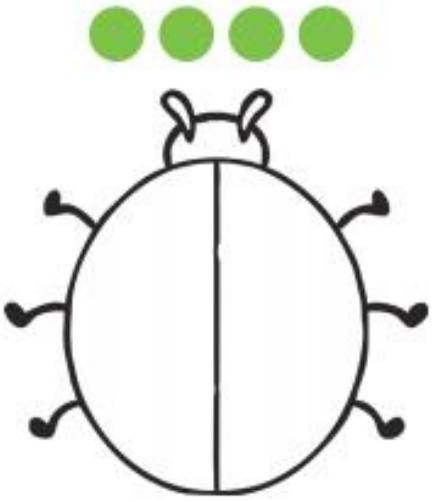

Half is _____

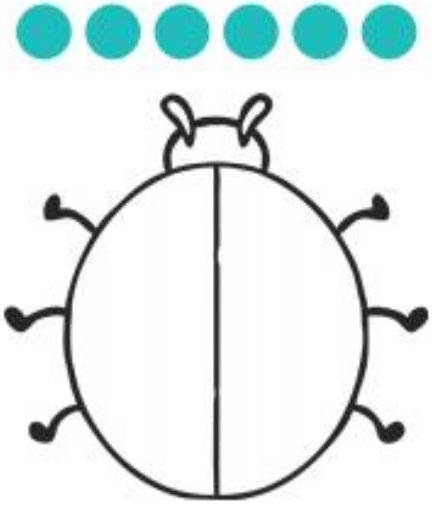

Half is _____

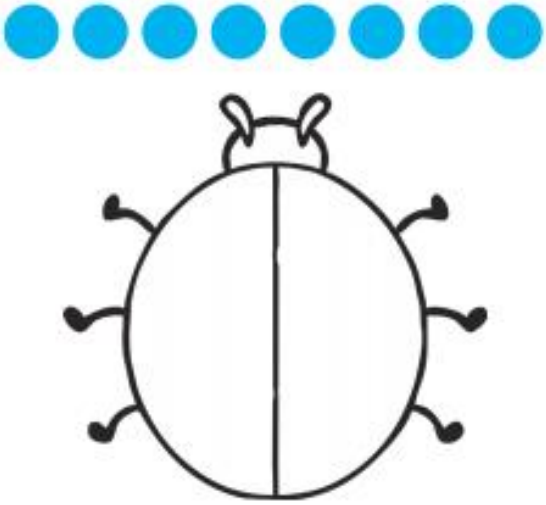

Half is _____

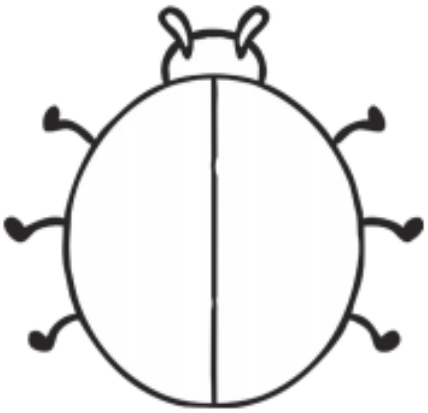

Half of 2 is _____

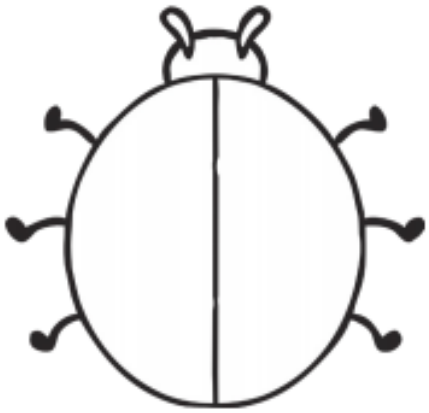

Half of 4 is _____

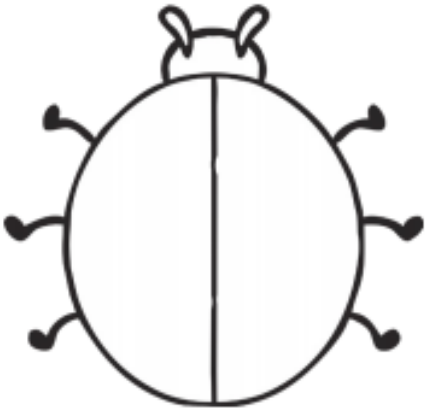

Half of 6 is _____

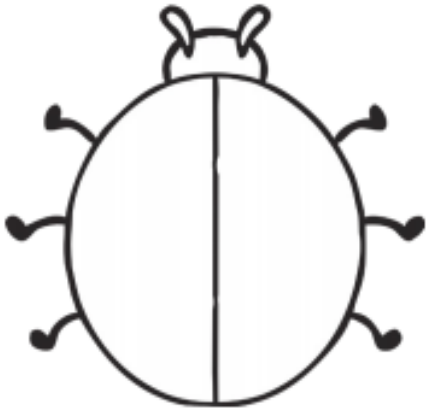

Half of 8 is _____

St. George's Day Addition to 10

Write the answers in the circles. Then, write the number sentence on the line below.

3 + 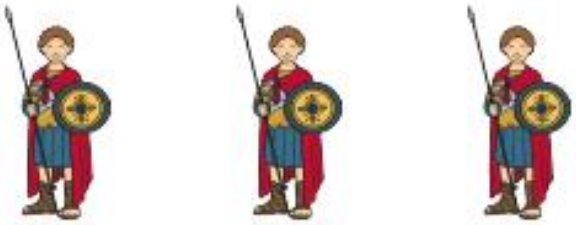 = ◯

0 + 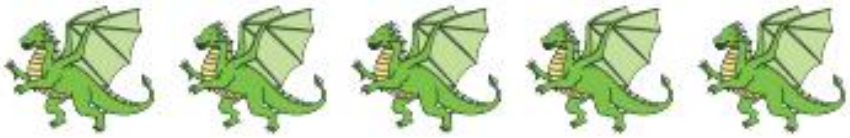 = ◯

2 + 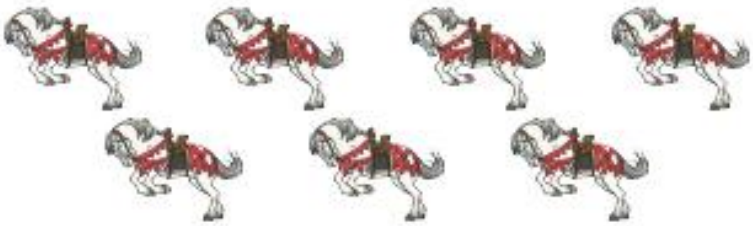 = ◯

5 + 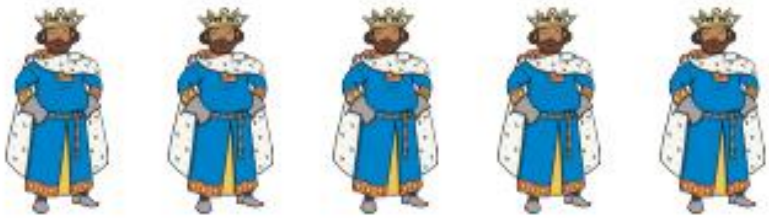 = ◯

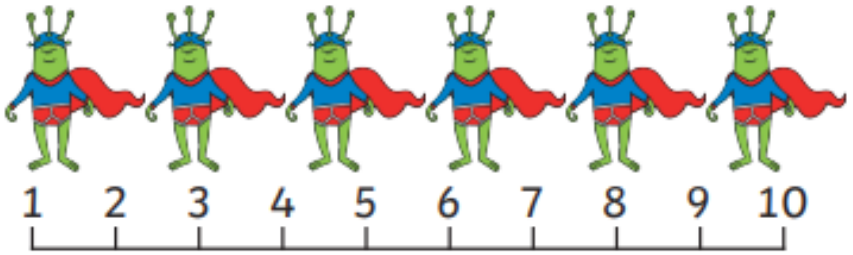

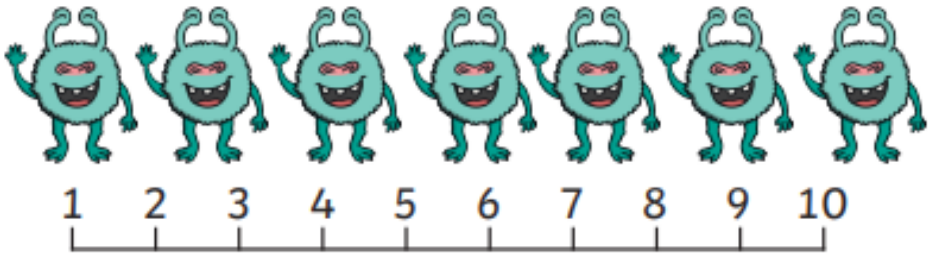

1 2 3 4 5 6 7 8 9 10

-5 =

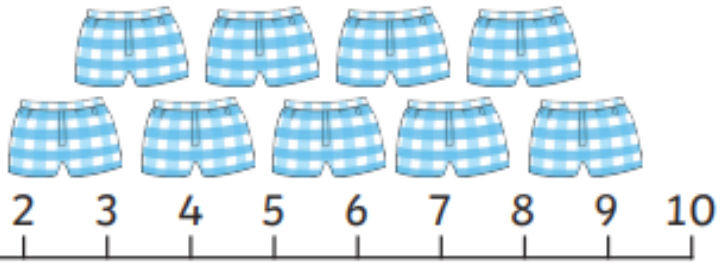

1 2 3 4 5 6 7 8 9 10

-1 =

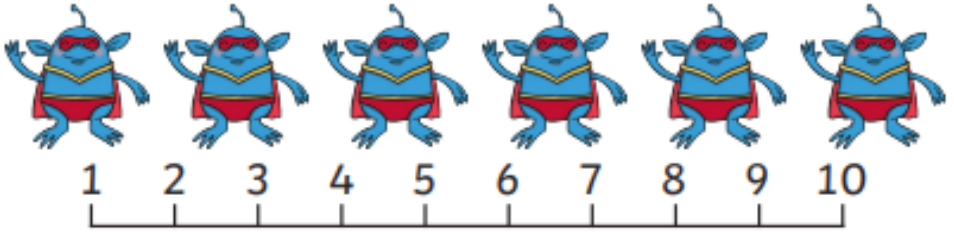

1 2 3 4 5 6 7 8 9 10

-2 =

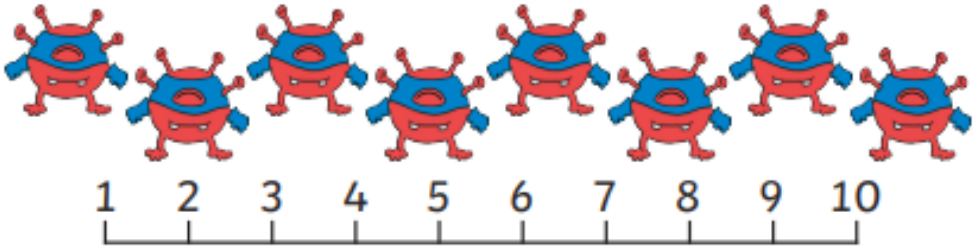

1 2 3 4 5 6 7 8 9 10

-5 =

1 2 3 4 5 6 7 8 9 10

-3 =

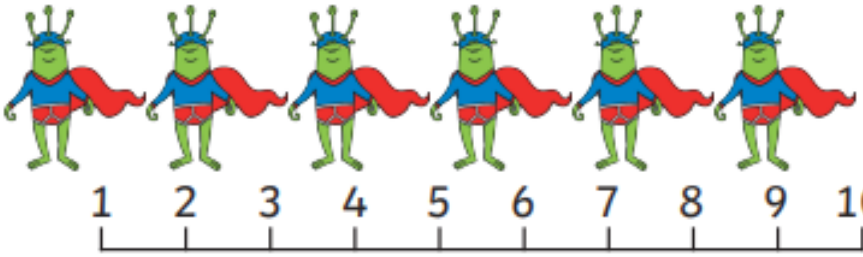 - ◯ = 1 2 3 4 5 6 7 8 9 10	0
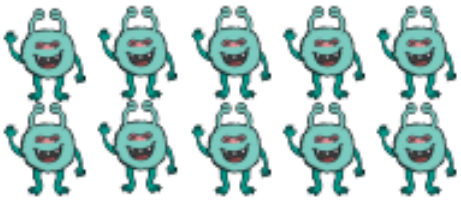 -5 = 1 2 3 4 5 6 7 8 9 10	
8 - ◯ = 1 2 3 4 5 6 7 8 9 10	1
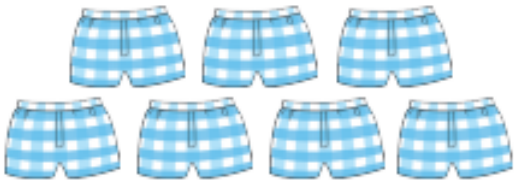 -4 = 1 2 3 4 5 6 7 8 9 10	
◯ - 2 = 1 2 3 4 5 6 7 8 9 10	7

Me

A picture of me

I like to...

My favourite food is...

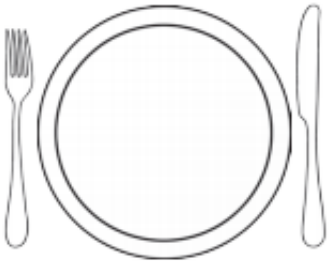

My favourite colour is...

My Friend

A picture of my friend

They like to...

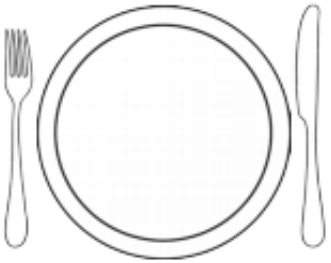

Their favourite food is...

Their favourite colour is...